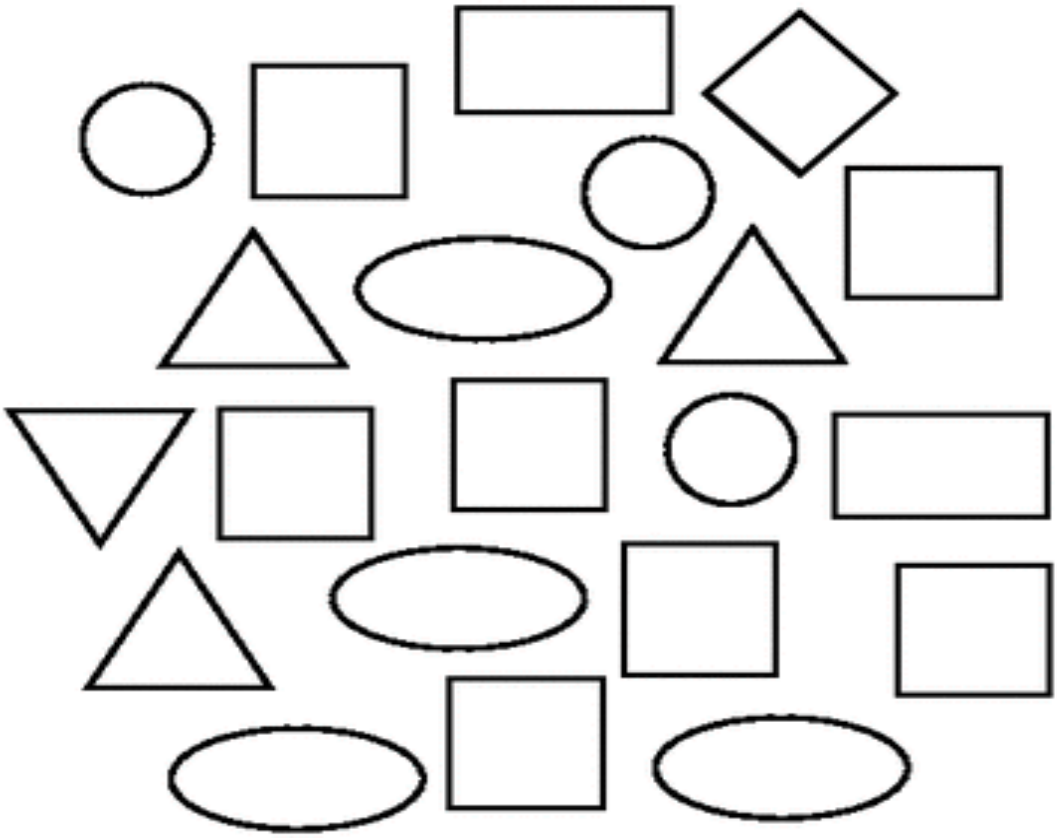

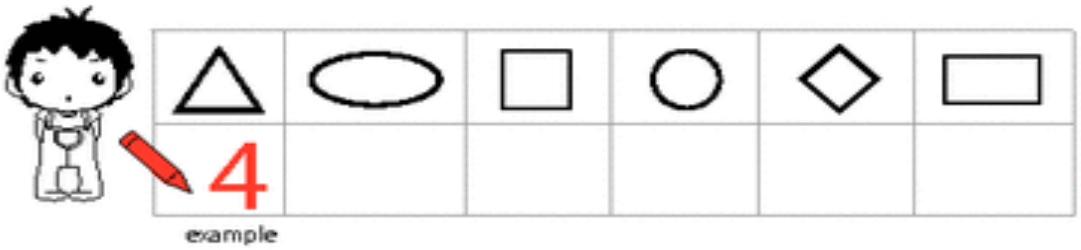

POIŠČI LIKE IN NATO V SPODNJO RAZPREDELNICO VPIŠI NJIHOVO ŠTEVILO.

IZRAČUNAJ, KOT KAŽE PRVI PRIMER.

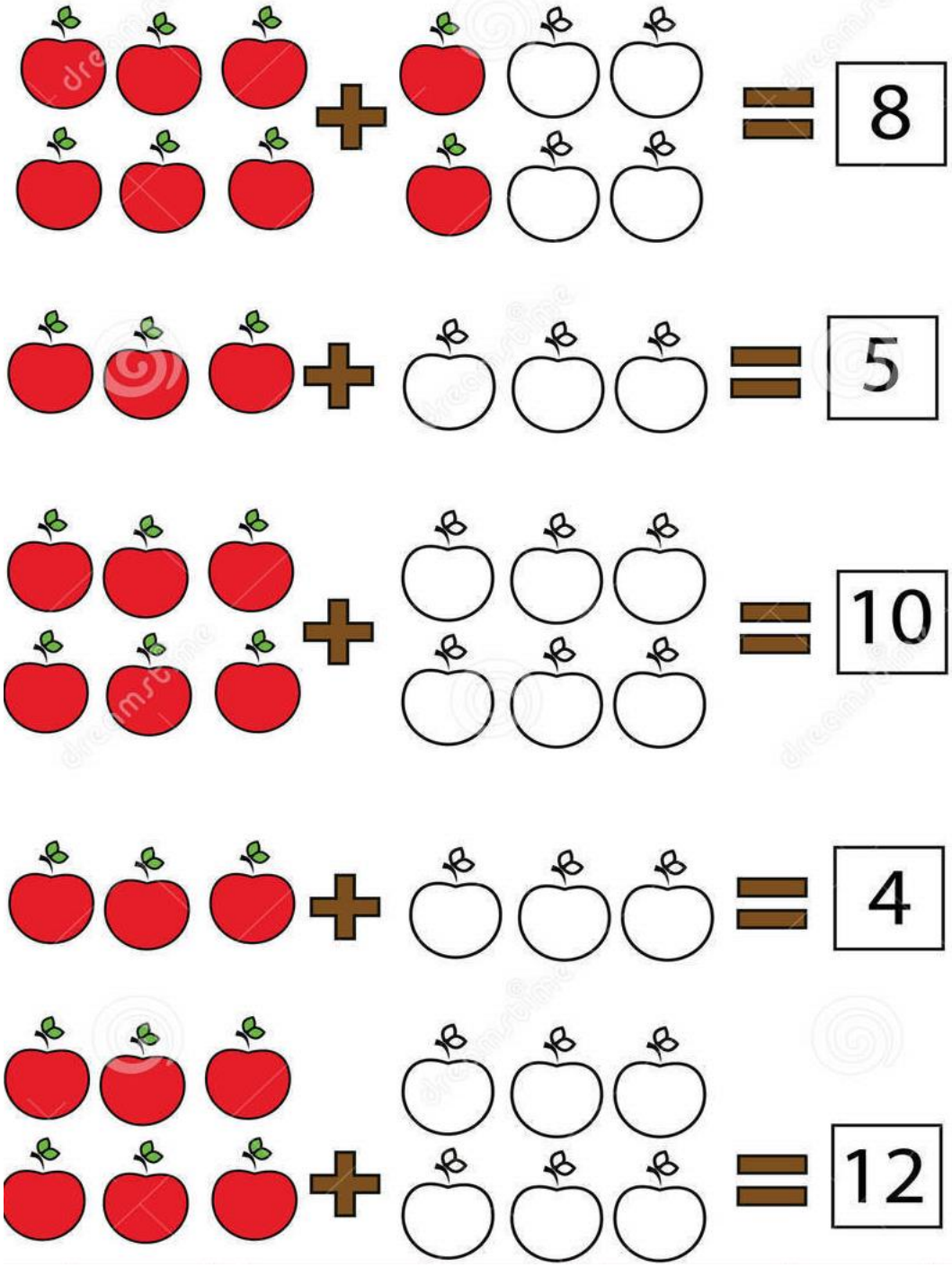

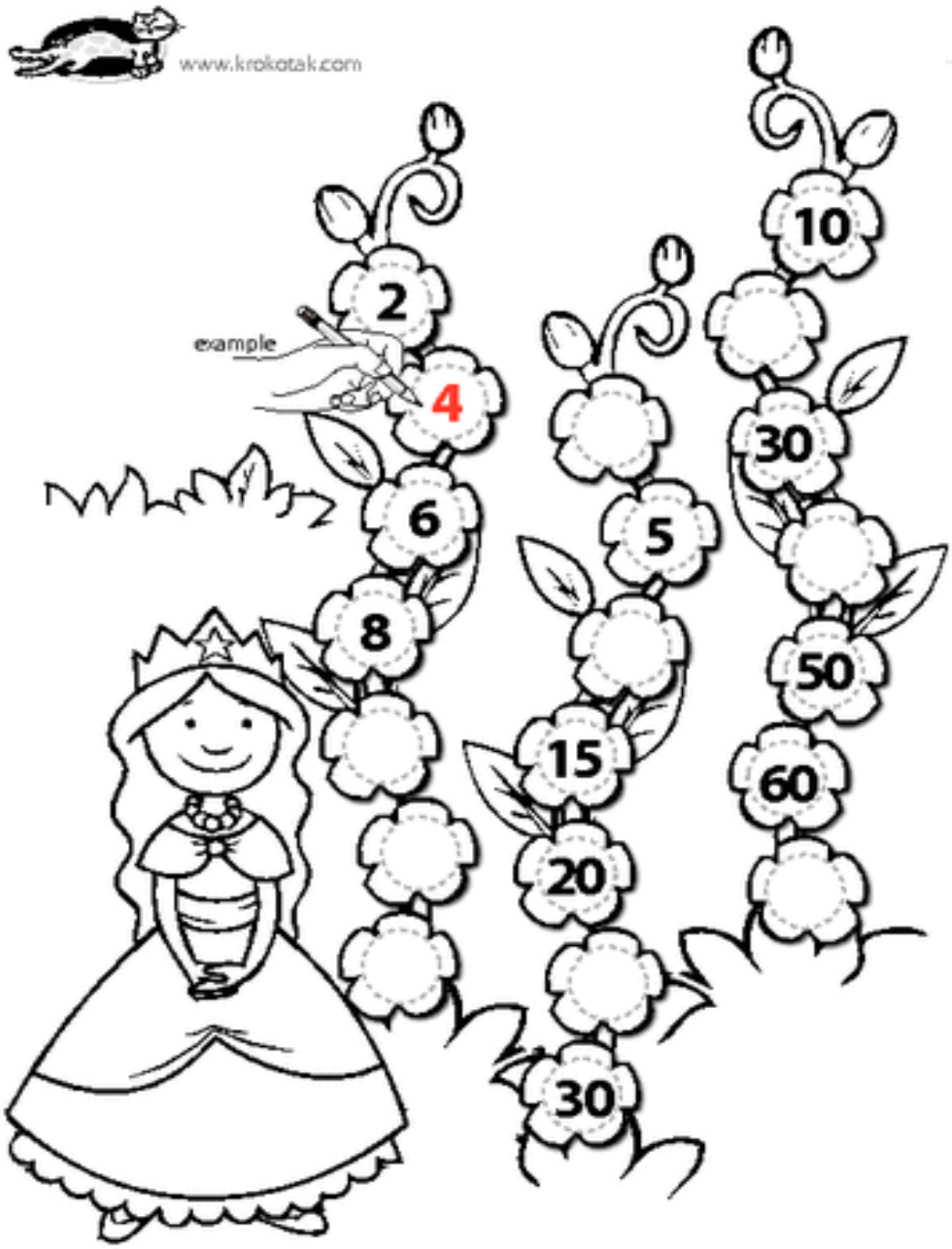

NAJPREJ UGOTOVI PRAVO ZAPOREDJE ŠTEVIL, NATO PA VPIŠI ŠE MANJKAJOČA ŠTEVILA. NA KONCU SLIKO POBARVAJ.

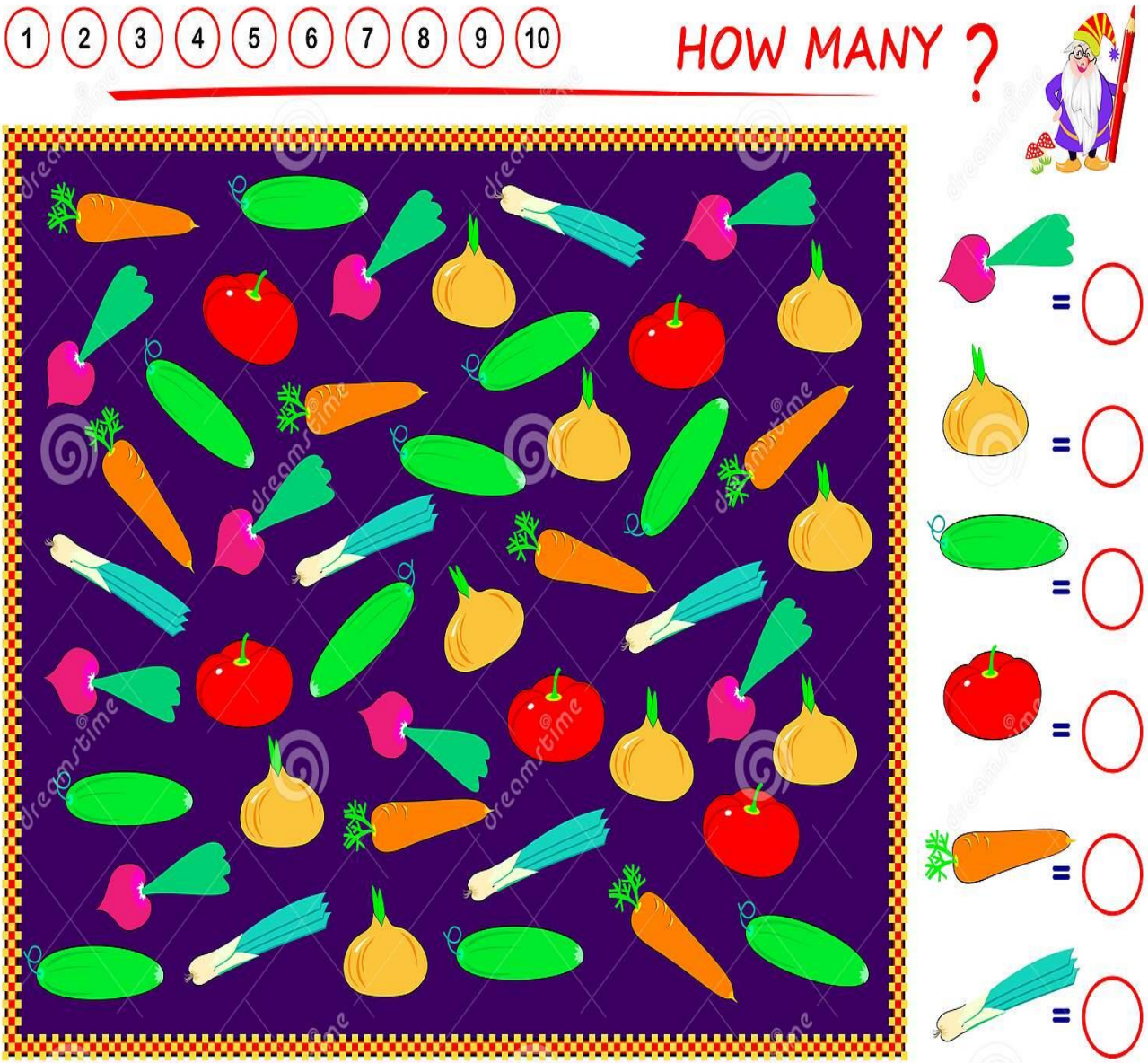

DOBRO SI OGLEJ SLIKO IN PREŠTEJ, KOLIKO JE DOLOČENE ZELENJAVE, NATO PA V KROGCE NA DESNI STRANI VPIŠI NJIHOVO ŠTEVILO.

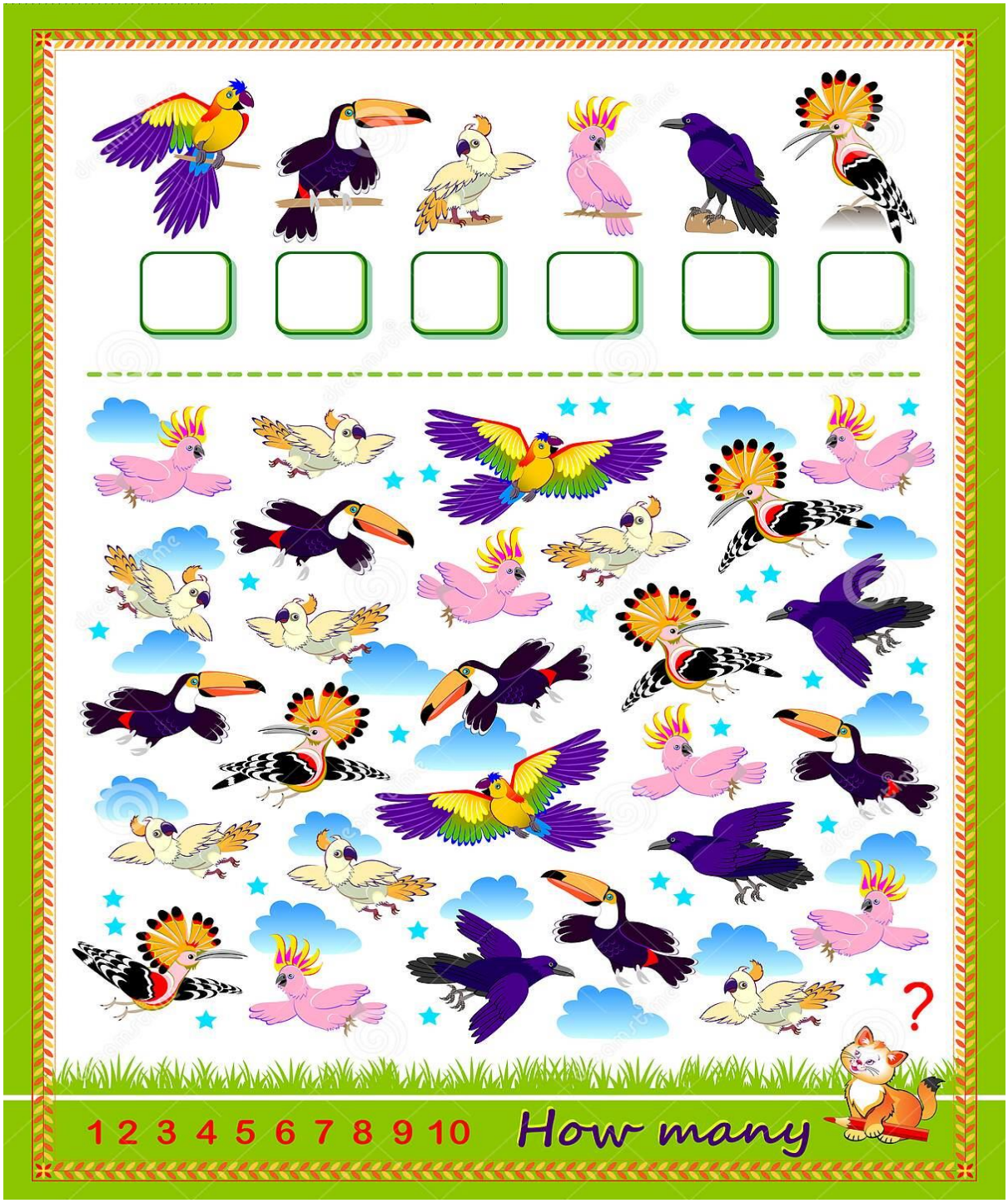

NA SLIKI JE ŠEST VRST PTIC. VSAKO VRSTO PREŠTEJ IN ŠTEVILO VPIŠI V USTREZNI KVADRATEK. KATERIH PTIC JE NAJVEČ?

Pripravila učiteljica Pavla

Vir: krokotak.com